EXERCISE 37

1. Fill in the blanks.

(a)

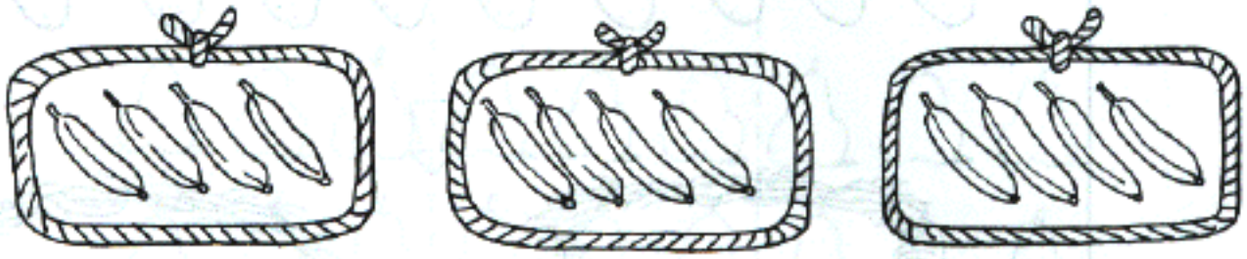

The bananas are put equally in _____ groups.

There are _____ bananas in each group.

(b)

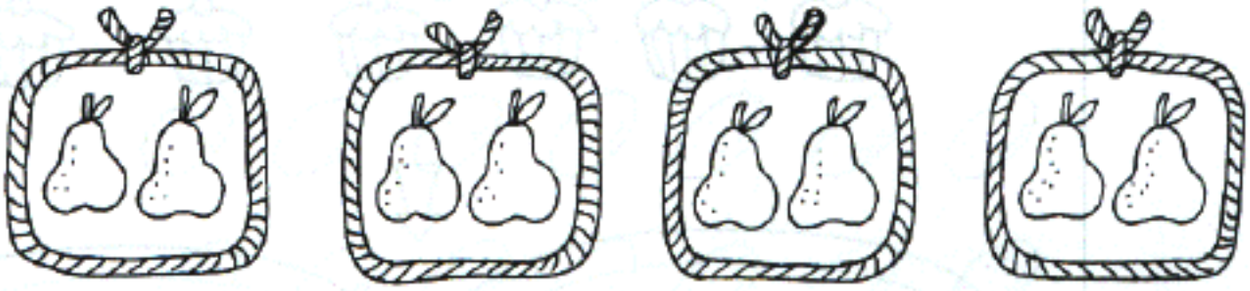

The pears are put equally in _____ groups.

There are _____ pears in each group.

(c)

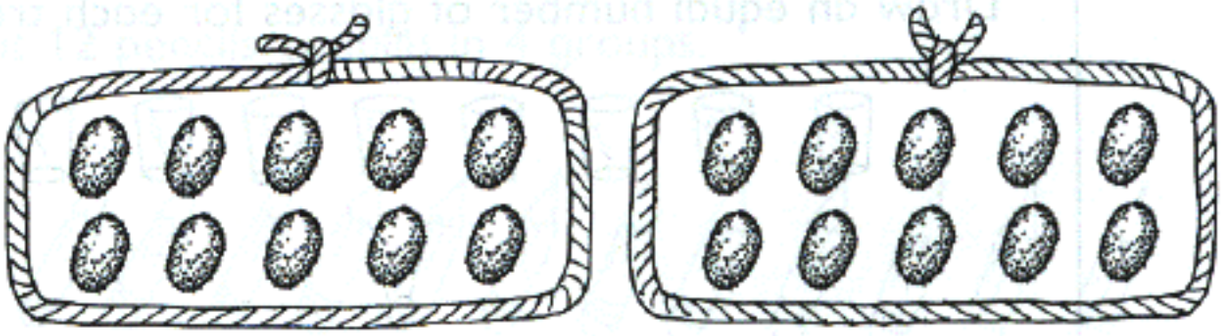

The kiwis are put equally in _____ groups.

There are _____ kiwis in each group.

EXERCISE 52

1. Write the numbers in order. Begin with the given number.

12 36 43 17	12 ◯ ◯ ◯ The smallest number is _____. The greatest number is _____.
29 50 52 38	52 ☐ ☐ ☐ The smallest number is _____. The greatest number is _____.
93 84 68 86	93 △ △ △ The smallest number is _____. The greatest number is _____.
60 95 72 58	58 ☐ ☐ ☐ The smallest number is _____. The greatest number is _____.

REVIEW 7

1.

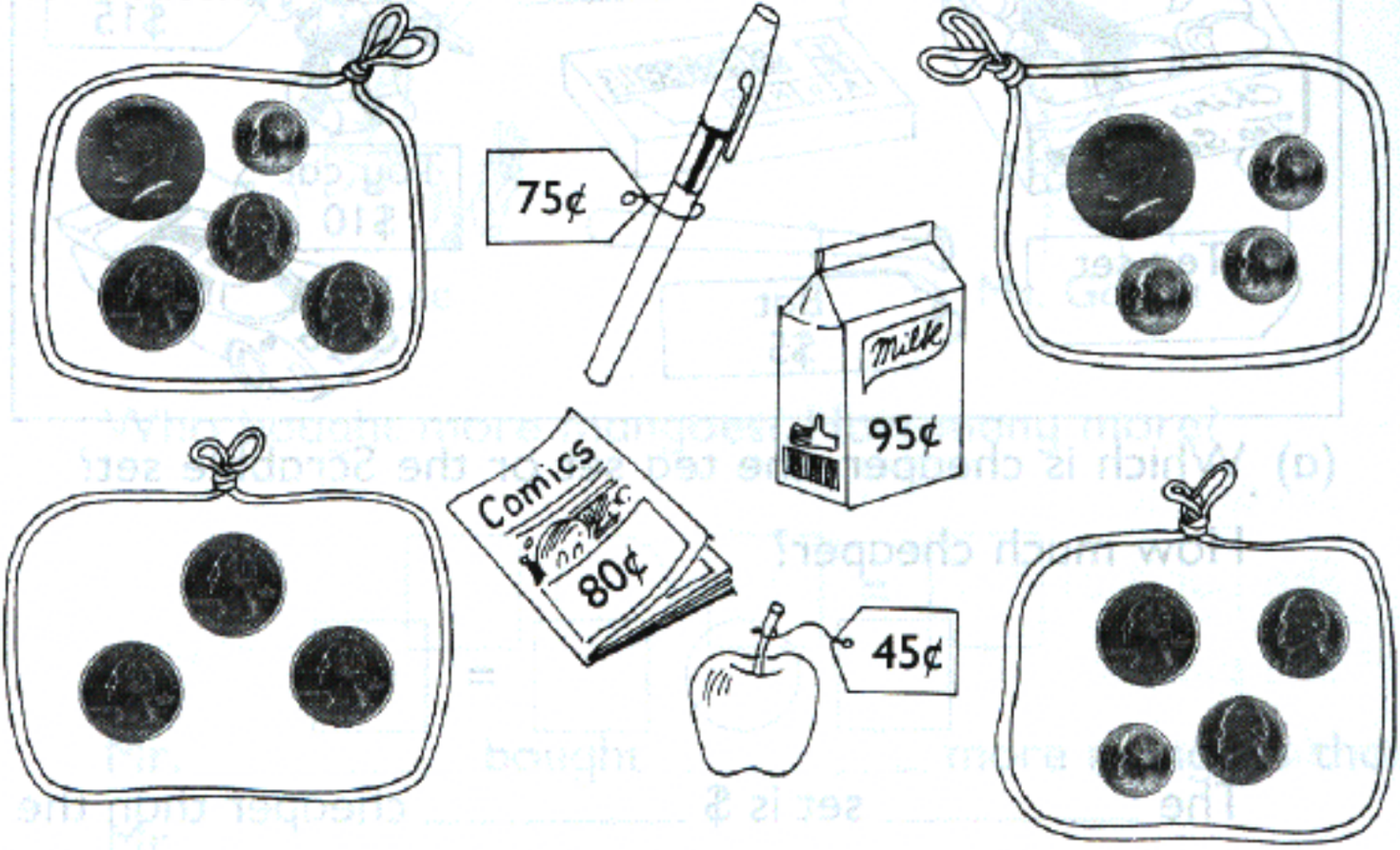

Match.

2. How much money is there in each set?

(a)

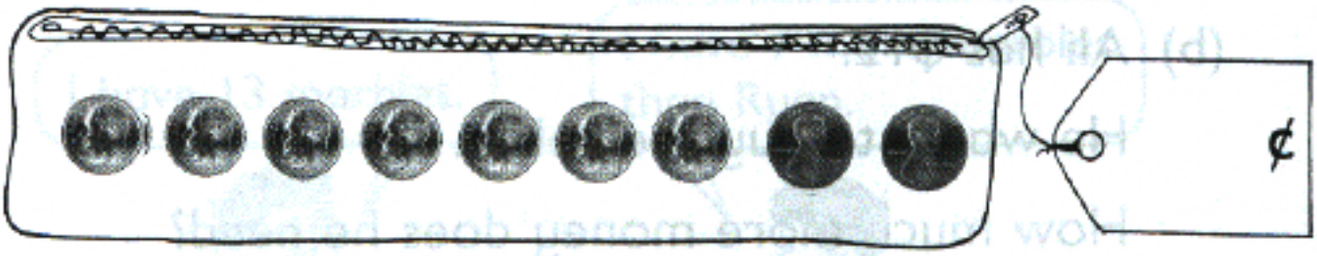

(b)

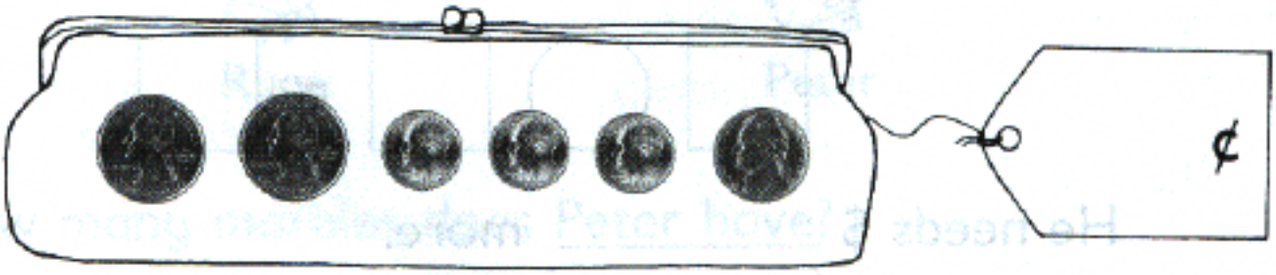

(c)

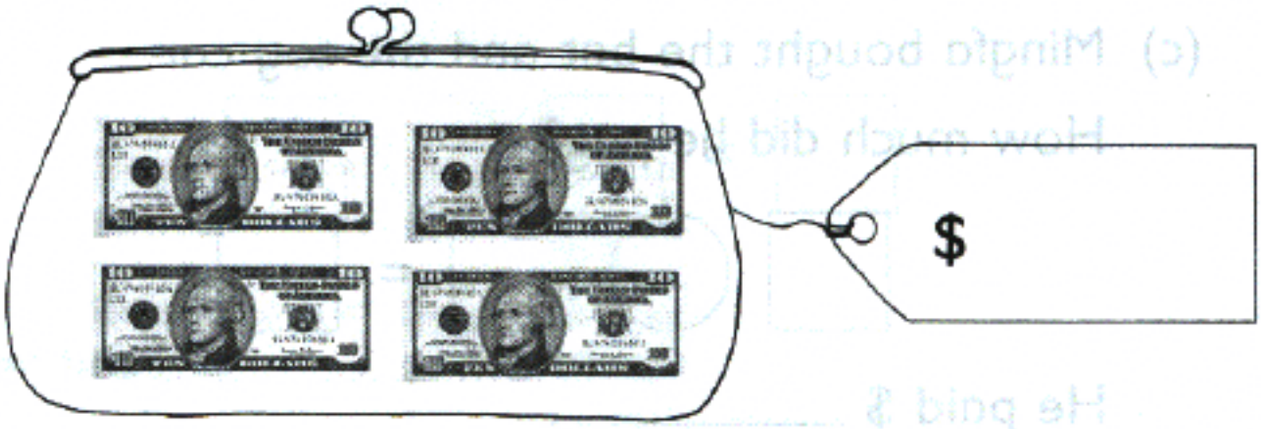